Notes Worksheet

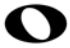 = How many Eight Notes?

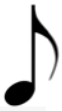 = How many Sixteenth Notes?

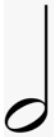 = How many Quarter Notes?

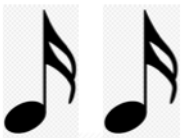 = How many Eight Notes?

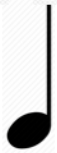 = How many sixteenth Notes?

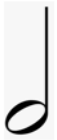 = How many eighth Notes?

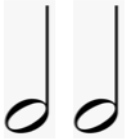 = How many whole Notes?

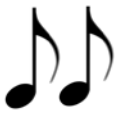 = How many quarter Notes?

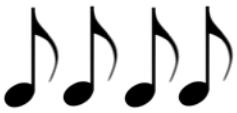 = How many sixteenth Notes?

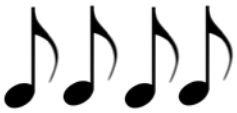 = How many quarter Notes?

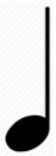 = How many eight Notes?